Session 7

Bivariate Data and Analysis

Key Terms for This Session

Previously Introduced

- mean
- standard deviation

New in This Session

- association
- bivariate analysis
- contingency table
- co-variation
- least squares line
- line of best fit
- quadrants
- scatter plot
- sum of squared errors

Introduction

In previous sessions, you provided answers to statistical problems by collecting and analyzing data on one variable. This kind of data analysis is known as univariate analysis. It is designed to draw out potential patterns in the variation in order to provide better answers to statistical questions. In your exploration of univariate analysis, you investigated several approaches to organizing data in graphs and tables, and you explored various numerical summary measures for describing characteristics of a distribution.

In this session, you will study statistical problems by collecting and analyzing data on two variables. This kind of data analysis, known as bivariate analysis, explores the concept of association between two variables. Association is based on how two variables simultaneously change together—the notion of co-variation.

Learning Objectives

The goal of this lesson is to understand the concepts of association and co-variation between two quantitative variables. In your investigation, you will do the following:

- Graph bivariate data in a scatter plot
- Divide the points in a scatter plot into four quadrants
- Summarize bivariate data in a contingency table
- Model linear relationships
- Explore the least squares line

Part A: Scatter Plots (45 minutes)

A Bivariate Data Question

Have you ever wondered whether tall people have longer arms than short people? We'll explore this question by collecting data on two variables—height and arm length (measured from left fingertip to right fingertip).

Ask a question:

One way to ask this question is, "Is there a positive association between height and arm span?"

Through this question, we are seeking to establish an association between height and arm span. A positive association between two variables exists when an increase in one variable generally produces an increase in the other. For example, the association between a student's grades and the number of hours per week that student spends studying is generally a positive association. A negative association, in contrast, exists when an increase in one variable generally produces a decrease in the other. For example, the association between the number of doctors in a country and the percentage of the population that dies before adulthood is generally a negative one.

There are many other ways to ask this same question about height and arm span. Here are two, which we will concentrate on in Part A:

- Do people with above-average arm spans tend to have above-average heights?
- Do people with below-average arm spans tend to have below-average heights?

Collect appropriate data:

In Session 1, measurements (in centimeters) were given for the heights and arm spans of 24 people. Here are the collected data, sorted by increasing order by arm span:

Person #	Arm Span	Height	Person #	Arm Span	Height
1	156	162	13	177	173
2	157	160	14	177	176
3	159	162	15	178	178
4	160	155	16	184	180
5	161	160	17	188	188
6	161	162	18	188	187
7	162	170	19	188	182
8	165	166	20	188	181
9	170	170	22	188	192
10	170	167	23	194	193
11	173	185	23	196	184
12	173	176	24	200	186

This is bivariate data, since two measurements are given for each person.

Problem A1. The data given above are sorted by arm span. Are they also sorted by height? If not exactly, are they generally sorted by height, and, if so, in which direction? Does this suggest any type of association between height and arm span?

Part A, cont'd.

Problem A2.

a. Measure the arm span (fingertip to fingertip) and height (without shoes) to the nearest centimeter for six people, including yourself.

b. Does the information you collected generally support or reject the observation you made in Problem A1?

c. Identify the person in the table whose arm span and height are closest to your own arm span and height.

Building a Scatter Plot

Analyze the data:

We will now begin our analysis of the bivariate data and explore the co-variation in the arm span and height data. Here again are the collected arm spans and heights for 24 people, sorted in increasing order by arm span:

Person #	Arm Span	Height	Person #	Arm Span	Height
1	156	162	13	177	173
2	157	160	14	177	176
3	159	162	15	178	178
4	160	155	16	184	180
5	161	160	17	188	188
6	161	162	18	188	187
7	162	170	19	188	182
8	165	166	20	188	181
9	170	170	22	188	192
10	170	167	23	194	193
11	173	185	23	196	184
12	173	176	24	200	186

Bivariate data analysis employs a special "X-Y" coordinate plot of the data that allows you to visualize the simultaneous changes taking place in two variables. This type of plot is called a scatter plot. **[See Note 1]**

For our data, we will assign the X and Y variables as follows:

X = Arm Span

Y = Height

To see how this works, let's examine the 10th person in the data table. Here are the measurements for Person 10:

X = Arm Span = 170 and Y = Height = 167

Note 1. The scatter plot, an essential component in this session, provides a graphical representation for bivariate data and for studying the relationship between two variables. Throughout this session, you will consider the connection between the graphical representations of concepts and numerical summary measures.

Remember that each person in the data is represented by the coordinate pair (X, Y), or one point in the scatter plot.

Part A, cont'd.

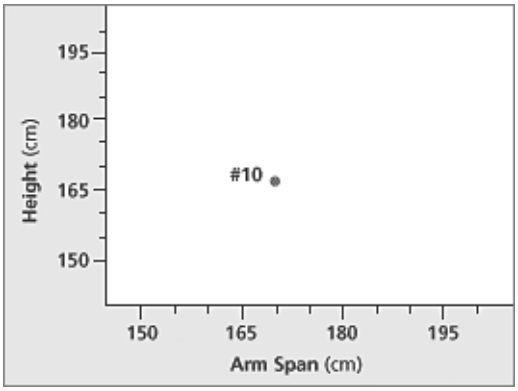

Person 10 is represented by the coordinate pair (170, 167) and is represented in the scatter plot as this point:

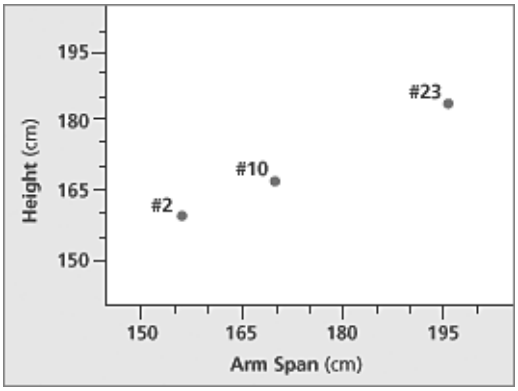

Let's add two more points to the scatter plot, corresponding to Persons 2 and 23:

Person #	Arm Span	Height
2	157	160
23	196	184

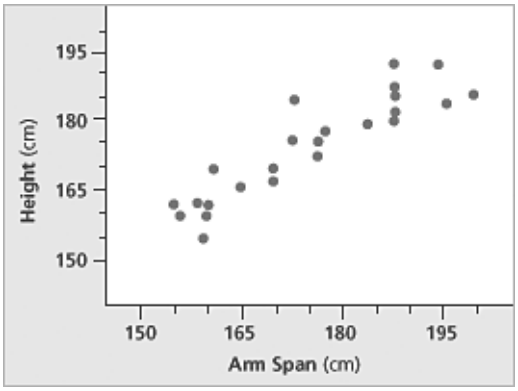

Here is the completed scatter plot for all 24 people:

Problem A3. Judging from the scatter plot, does there appear to be a positive association between arm span and height? That is, does an increase in arm span generally lead to an increase in height?

Part A, cont'd.

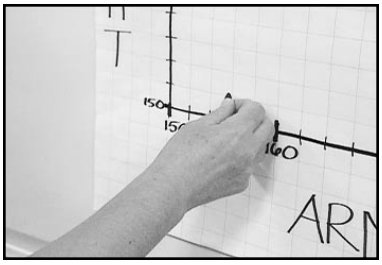

Video Segment (approximate time: 4:34-5:59): You can find this segment on the session video approximately 4 minutes and 34 seconds after the Annenberg/CPB logo. Use the video image to locate where to begin viewing.

In this video segment, Professor Kader introduces bivariate analysis. The participants measure their heights and arm spans and then create a scatter plot of the data. Professor Kader then asks them to analyze the association between the two variables, height and arm span.

The scatter plot illustrates the general nature of the association between arm span and height. Reading from left to right on the horizontal scale, you can observe that narrow arm spans tend to be associated with people who are shorter, and wider arm spans tend to be associated with people who are taller—that is, there appears to be an overall positive association between arm span and height.

A Further Question

Now that we have established that there is a positive association between arm span and height, a new question emerges: How strong is the association between arm span and height? Here again is the data for the 24 people:

Person #	Arm Span	Height	Person #	Arm Span	Height
1	156	162	13	177	173
2	157	160	14	177	176
3	159	162	15	178	178
4	160	155	16	184	180
5	161	160	17	188	188
6	161	162	18	188	187
7	162	170	19	188	182
8	165	166	20	188	181
9	170	170	22	188	192
10	170	167	23	194	193
11	173	185	23	196	184
12	173	176	24	200	186

In order to answer this question, let's note the mean arm span and height for these 24 adults:

Mean arm span = 175.5 cm

Mean height = 174.8 cm

Problem A4.

a. Is your arm span and height above the average of these 24 adults?

b. How many of the 24 people have above-average arm spans?

c. How many of the 24 people have above-average heights?

d. It is possible to divide the 24 people into four categories: above-average arm span and above-average height; above-average arm span and below-average height; below-average arm span and above-average height; and below-average arm span and below-average height. How many of the 24 people fall into each of these categories?

Part A, cont'd.

Problem A5.

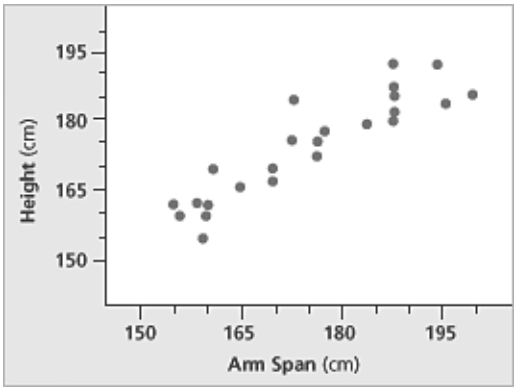

a. Where would your arm span and height appear on the scatter plot?

b. Can you identify a person with an above-average arm span and height?

c. Can you identify a person with a below-average arm span and an above-average height?

d. Can you identify a person with a below-average arm span and height?

e. Can you identify a person with an above-average arm span and a below-average height?

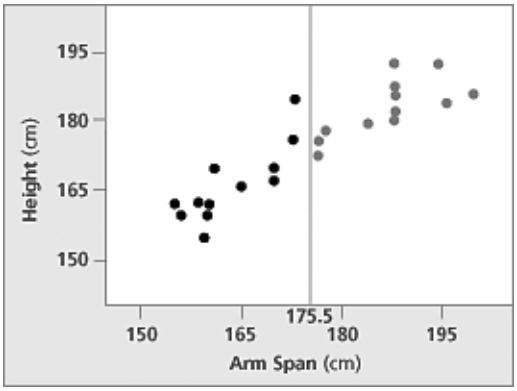

Problem A6. Adding a vertical line to the scatter plot that intersects the arm span (X) axis at the mean, 175.5 cm, separates the points into two groups:

a. Note that there are 12 arm spans above the mean and 12 below. Will this always happen? Why or why not?

b. What is true about anyone whose point in the scatter plot appears to the right of this line? What is true about anyone whose point appears to the left of this line?

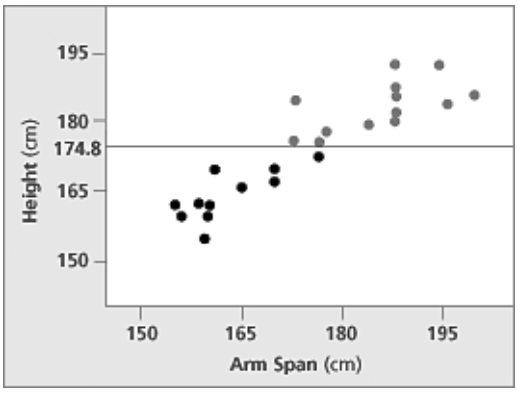

Problem A7. Adding a horizontal line to the scatter plot that intersects the height (Y) at the mean, 174.8 cm, also separates the points into two groups:

What is true about anyone whose scatter plot point appears above this line? How many such points are there?

Part A, cont'd.

Problem A8. Plot your own measurements and those of the other subjects you measured onto the scatter plot in problem A5 and calculate the new means.

Try It Online! **www.learner.org**

This problem can be explored online as an Interactive Activity. Go to the *Data Analysis, Statistics, and Probability* Web site at www.learner.org/learningmath and find Session 7, Part A, Problem A8.

Quadrants

With bivariate data, there are four possible categories of data pairs. Accordingly, each person in the table can be placed into one of four categories:

a. People with above-average arm spans and heights are noted with *.

b. People with below-average arm spans and above-average heights are noted with #.

c. People with below-average arm spans and heights are noted with +.

d. People with above-average arm spans and below-average heights are noted with x.

Arm Span	Height
156+	162
157+	160
159+	162
160+	155
161+	160
161+	162
162+	170
165+	166
170+	170
170+	167
173#	185
173#	176
177x	173
177*	176
178*	178
184*	180
188*	188
188*	187
188*	182
188*	181
188*	192
194*	193
196*	184
200*	186

Part A, cont'd.

We can represent these categories similarly on the scatter plot:

a. Points for people with above-average arm spans and heights are in light gray.

b. Points for people with below-average arm spans and above-average heights are in bold black.

c. Points for people with below-average arm spans and heights are shown with stars.

d. Points for people with above-average arm spans and below-average heights are outlined.

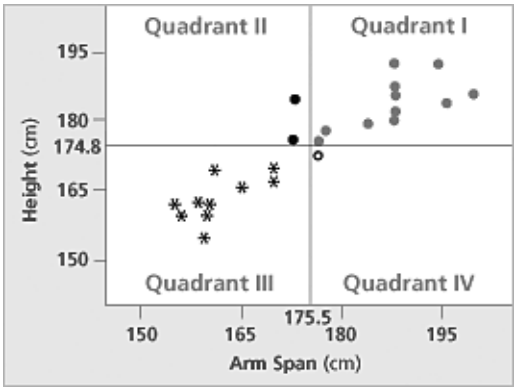

Adding both the vertical line at the mean arm span (175.5 cm) and the horizontal line at the mean height (174.8 cm) separates the points in the scatter plot into four groups, known as quadrants:

Problem A9. Use this scatter plot to answer the following:

a. Describe the heights and arm spans of people in Quadrant I.

b. Describe the heights and arm spans of people in Quadrant II.

c. Describe the heights and arm spans of people in Quadrant III.

d. Describe the heights and arm spans of people in Quadrant IV.

Problem A10.

a. Based on the scatter plot, do most people with above-average arm spans also have above-average heights?

b. Based on the scatter plot, do most people with below-average arm spans also have below-average heights?

Part B: Contingency Tables (20 minutes)

Making a Contingency Table

In Part A, you examined bivariate data—data on two variables—graphed on a scatter plot. Another useful representation of bivariate data is a contingency table, which indicates how many data points are in each quadrant.

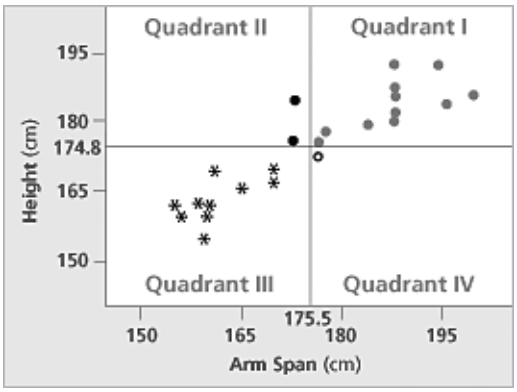

Take another look at the scatter plot from Part A, with the quadrants indicated.

Recall that:

- Quadrant I has points that correspond to people with above-average arm spans and heights.
- Quadrant II has points that correspond to people with below-average arm spans and above-average heights.
- Quadrant III has points that correspond to people with below-average arm spans and heights.
- Quadrant IV has points that correspond to people with above-average arm spans and below-average heights.

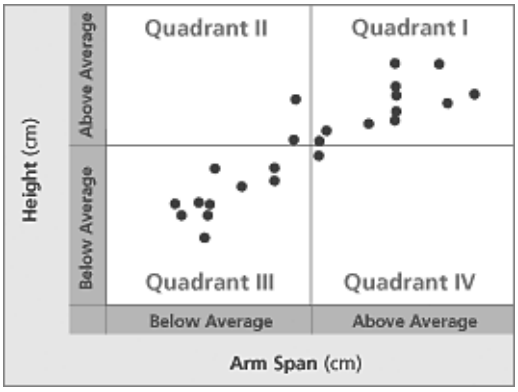

The following diagram summarizes this information:

If you count the number of points in each quadrant on the scatter plot, you get the following summary, which is called a contingency table:

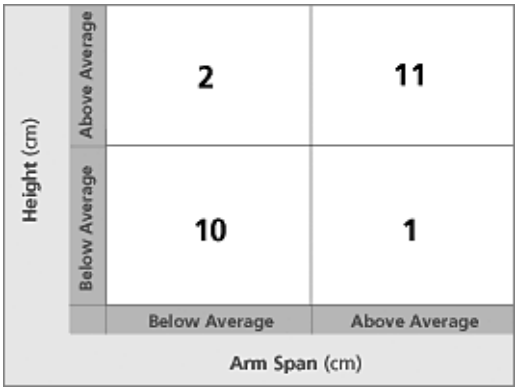

Part B, cont'd.

Problem B1. Use the counts in this contingency table to answer the following:

a. Do most people with below-average arm spans also have below-average heights?

b. Do most people with above-average arm spans also have above-average heights?

c. What do these answers suggest?

The column proportions and percentages are also useful in summarizing these data:

Column proportions:

Height (cm)	Below Average	Above Average
Above Average	2/12	11/12
Below Average	10/12	1/12
Column Total	12/12	12/12

Arm Span (cm)

Column percentages:

Height (cm)	Below Average	Above Average
Above Average	16.7%	91.7%
Below Average	83.3%	8.3%
Column Total	100%	100%

Arm Span (cm)

Note that there are 12 people with below-average arm spans. Most of them (10/12, or 83.3%) are also below average in height. Also, there are 12 people with above-average arm spans. Most of them (11/12, or 91.7%) are also above average in height.

Note that the proportions and percentages are counted for the groups of arm spans only. The proportion 2/12 in the upper left corner of the table means that two out of 12 people with below-average arm spans also have above-average heights.

It is important to note that the proportions across each row may not add up to 1. When we look at column proportions, we divide the values in the contingency table by the total number of values in the column, rather than in the row. In this example, there are 13 values in the first row, but there are 12 values in the column; therefore, we're looking at proportions of 12 rather than 13.

Percentages are equivalent to proportions but can be more descriptive for interpreting some results.

Since 91.7% of the people with above-average arm spans are also above average in height, and 83.3% of the people with below-average arm spans are also below average in height, this indicates a strong positive association between arm span and height. Note that in this study, we're using the word "strong" in a subjective way; we have not defined a specific cut-off point for a "strong" versus a "not strong" association.

Part B, cont'd.

Problem B2. Use the counts in the contingency table (repeated below) to answer the following:

Height (cm)	Below Average	Above Average
Above Average	2	11
Below Average	10	1

Arm Span (cm)

a. Do most people with below-average heights also have below-average arm spans?

b. Do most people with above-average heights also have above-average arm spans?

Problem B3. Perform the calculations to find the totals for the row proportions and row percentages for this data. Note that there are 13 people whose heights are above average and 11 whose heights are below average; this will have an effect on the proportions and percentages you calculate. Do you find a strong positive association between height and arm span?

Row proportions:

Height (cm)	Below Average	Above Average
Above Average	2/13	11/13
Below Average	10/11	1/11

Arm Span (cm)

Row percentages:

Height (cm)	Below Average	Above Average
Above Average	15.4%	84.6%
Below Average	90.9%	9.1%

Arm Span (cm)

[See Tip B3, page 222]

Part C: Modeling Linear Relationships (35 minutes)

How Square Can You Be?

In Parts A and B, you confirmed that there is a strong positive association between height and arm span. In Part C, we will investigate this association further. **[See Note 2]**

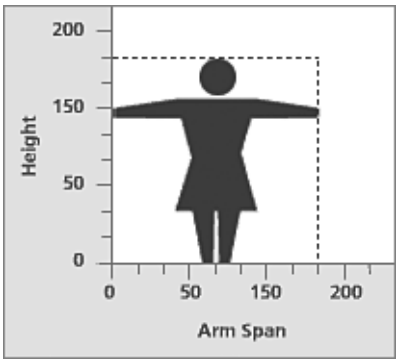

The illustration below suggests that a person's arm span should be the same as her or his height—in which case a person could be considered a "square." Is this correct?

Ask a question:

Do most people have heights and arm spans that are approximately the same? That is, are most people "square"?

Note 2. The investigations in Part B demonstrated an association between height and arm span. In Part C, you will investigate the nature of this relationship. This provides an introduction to the underlying concepts of modeling linear relationships, a topic investigated in more detail in Part D.

Take time to think through the graphical representation of "Height - Arm Span." How does this relate to the vertical distance from any point to the line Height = Arm Span?

Part C, cont'd.

Problem C1. Why is this *not* the same as establishing an association between height and arm span?

Collect appropriate data:

We'll use the same set of measurements for 24 people:

Person #	Arm Span	Height	Person #	Arm Span	Height
1	156	162	13	177	173
2	157	160	14	177	176
3	159	162	15	178	178
4	160	155	16	184	180
5	161	160	17	188	188
6	161	162	18	188	187
7	162	170	19	188	182
8	165	166	20	188	181
9	170	170	22	188	192
10	170	167	23	194	193
11	173	185	23	196	184
12	173	176	24	200	186

Problem C2.

Analyze the data:

Compare the measurements for the six heights and arm spans you collected, including your own. How many people are "squares"—i.e., their arm spans and heights are the same? For how many people are these measurements approximately the same?

To measure the differences between height and arm span, let's look at the numerical differences between the two. In these problems, we will use "Height - Arm Span" as the measure of the difference between height and arm span.

Problem C3. Consider the difference:

Height - Arm Span

a. If you know only that this difference is positive, what does it tell you about a person? What does it not tell you?

b. If you know that this difference is negative, what does it tell you? What does it not tell you?

c. If you know that this difference is 0, what does it tell you?

Part C, cont'd.

Analyzing the Differences

Here again is the data table for the 24 people we have been studying—but it now includes a column to show the difference between height and arm span for each person:

Person #	Arm Span	Height	Height - Arm Span
1	156	162	6
2	157	160	3
3	159	162	3
4	160	155	-5
5	161	160	-1
6	161	162	1
7	162	170	8
8	165	166	1
9	170	170	0
10	170	167	-3
11	173	185	12
12	173	176	3
13	177	173	-4
14	177	176	-1
15	178	178	0
16	184	180	-4
17	188	188	0
18	188	187	-1
19	188	182	-6
20	188	181	-7
21	188	192	4
22	194	193	-1
23	196	184	-12
24	200	186	-14

Problem C4. Let's consider five of the people we have studied: Persons 1, 6, 9, 14, and 19. Use the table to determine the following:

a. Which of the five people have heights that are greater than their arm spans?

b. Which of the five people have heights that are less than their arm spans?

c. Which of the five has the greatest difference between height and arm span?

d. Which of the five has the smallest difference between height and arm span?

Part C, cont'd.

Problem C5. Use the table to determine the following:

a. How many of the 24 people have heights that are greater than their arm spans?

b. How many of the 24 people have heights that are less than their arm spans?

c. How many of the 24 people have heights that are equal to their arm spans?

d. Which six people are the closest to being square without being perfectly square?

e. Which five are the farthest from being square?

Problem C6.

a. How many of the 24 people have heights and arm spans that differ by more than 6 cm?

b. How many people have heights and arm spans that differ by less than 3 cm?

Using a Scatter Plot

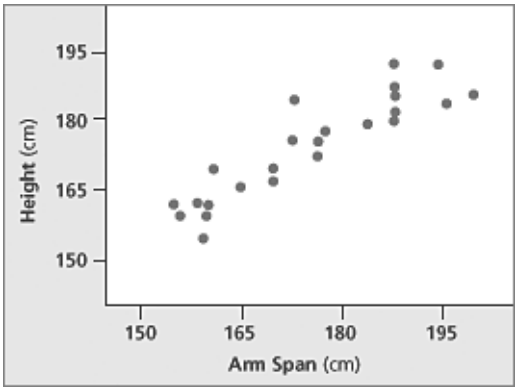

A scatter plot is also useful in investigating the nature of the relationship between height and arm span. Here is the scatter plot of the 24 heights and arm spans:

Consider these people from the data table:

Person #	Arm Span	Height	Height - Arm Span
1	156	162	6
6	161	162	1
9	170	170	0
14	177	176	-1
19	188	182	-6

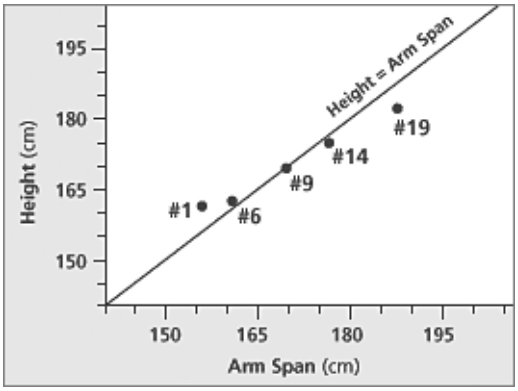

The scatter plot at right shows the five points for these people together with a graph of the line Height = Arm Span. We draw such lines to explore potential models for describing the relationship between two variables, such as height and arm span:

Part C, cont'd.

Problem C7.

a. Why is the point for Person 1 above the line Height = Arm Span?

b. Why is the point for Person 9 on the line Height = Arm Span?

c. Why is the point for Person 19 below the line Height = Arm Span?

d. Why is it helpful to draw the line where Height = Arm Span? How might this line help us analyze differences?

Problem C8. The points for Person 1 and Person 6 are both above the line. Why is the point for Person 1 farther away from the line?

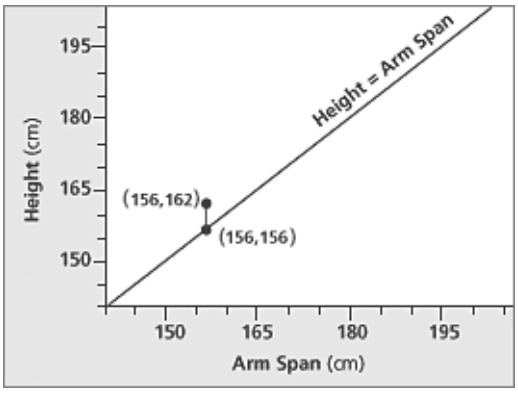

Person 1 has an arm span of 156 cm and a height of 162 cm, which is the coordinate point (156,162) in the scatter plot. A hypothetical person represented by the coordinate point (156,156) would be on the line Height = Arm Span, as shown below:

The vertical distance from a point to the line is the absolute value of the difference in y-coordinates from the first point and the point on the line directly above (or below) that point. In this case, Person 1's point (156,162) is six above the line's point (156,156). Therefore, the vertical distance from Person 1's point to the line is 6.

Put another way, the vertical distance from (156,162) to the line Height = Arm Span is the magnitude (or absolute value) of the difference between the height and the arm span.

The vertical distance is: |Height - Arm Span| = |162 - 156| = |6| = 6.

In a similar way, the vertical distance from the point for Person 6 (which is [161,162]) to the line Height = Arm Span is: |Height - Arm Span| = |162 - 161| = |1| = 1.

Problem C9. The points for Persons 14 and 19 are both below the line Height = Arm Span. Determine the vertical distance from each of their points to the line.

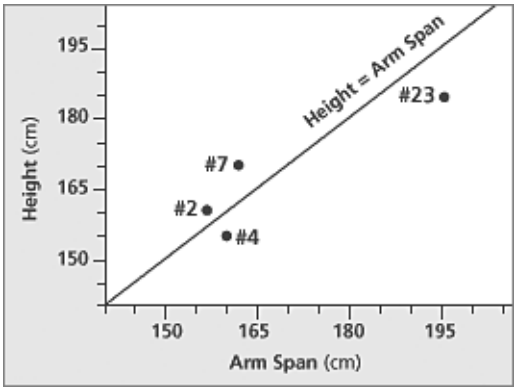

Problem C10. The following scatter plot shows four points corresponding to four new people and the graph of the line Height = Arm Span:

Consider the four points corresponding to Persons 2, 4, 7, and 23. Use the scatter plot to determine the following:

a. Which of the four people have heights greater than their arm spans?

b. Which of the four people have heights that are less than their arm spans?

c. Which of the four has the greatest difference between height and arm span?

d. Which of the four has the smallest difference between height and arm span?

[See Tip C10, page 222]

Part C, cont'd.

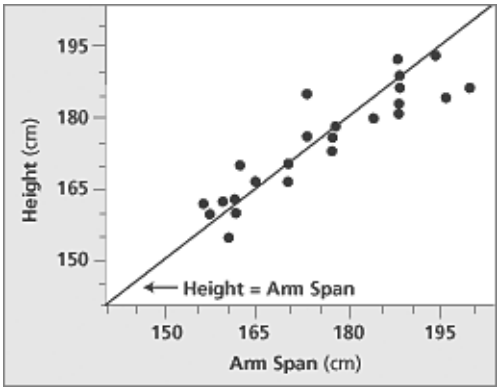

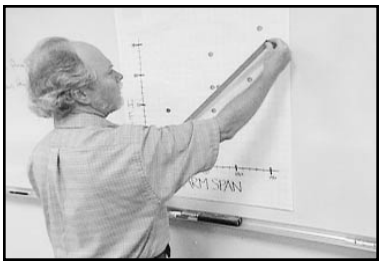

Problem C11. Here is the scatter plot of all 24 people and the graph of the line Height = Arm Span:

Use the scatter plot to help you answer these questions.

a. How many of the 24 people have heights greater than their arm spans?

b. How many of the 24 people have heights less than their arm spans?

c. How many of the 24 people have heights equal to their arm spans?

d. Which three points represent the greatest differences between height and arm span?

e. Other than the points that fall on the line Height = Arm Span, which six points represent the smallest differences between height and arm span?

Video Segment (approximate time: 9:00-10:23): You can find this segment on the session video approximately 9 minutes and 0 seconds after the Annenberg/CPB logo. Use the video image to locate where to begin viewing.

In this video segment, Professor Kader draws the line Y = X on the class's scatter plot and asks participants to consider points in relation to this line.

Part D: Fitting Lines to Data (60 minutes)

Trend Lines

In Parts A and B, you confirmed that there is a strong positive association between height and arm span—short people tend to have short arms, and tall people tend to have long arms. In Part C, you investigated the nature of the relationship between height and arm span by graphing the line Height = Arm Span on a scatter plot of collected data. In Part D, using the same data you've been working with, you will investigate the use of other lines as potential models for describing the relationship between height and arm span, and you will explore various criteria for selecting the best line.

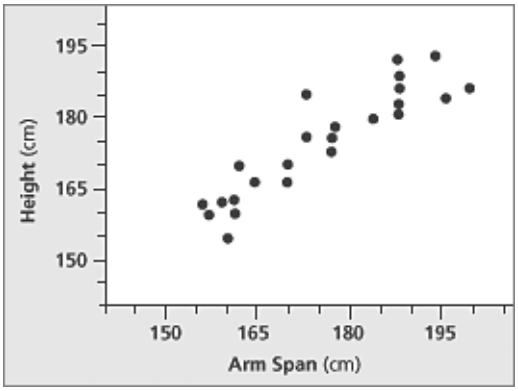

Again, here is the scatter plot of the 24 people's data:

Problem D1. Describe the trend in the data points—in other words, how would you describe the general positioning of the points in the scatter plot? What does this trend tell you about the relationship between height and arm span?

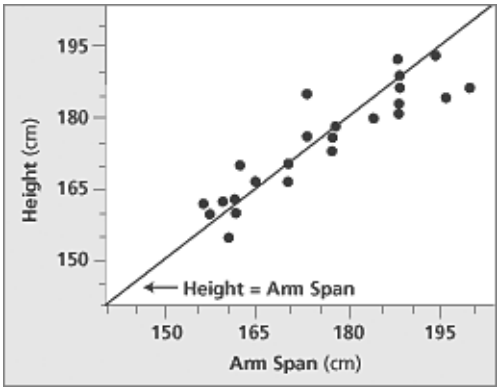

Problem D2. Now let's take another look at the scatter plot with the line Height = Arm Span graphed:

a. Does this line generally provide an accurate description of the trend in the scatter plot?

b. Do you think there might be a better line for describing this trend?

Part D, cont'd.

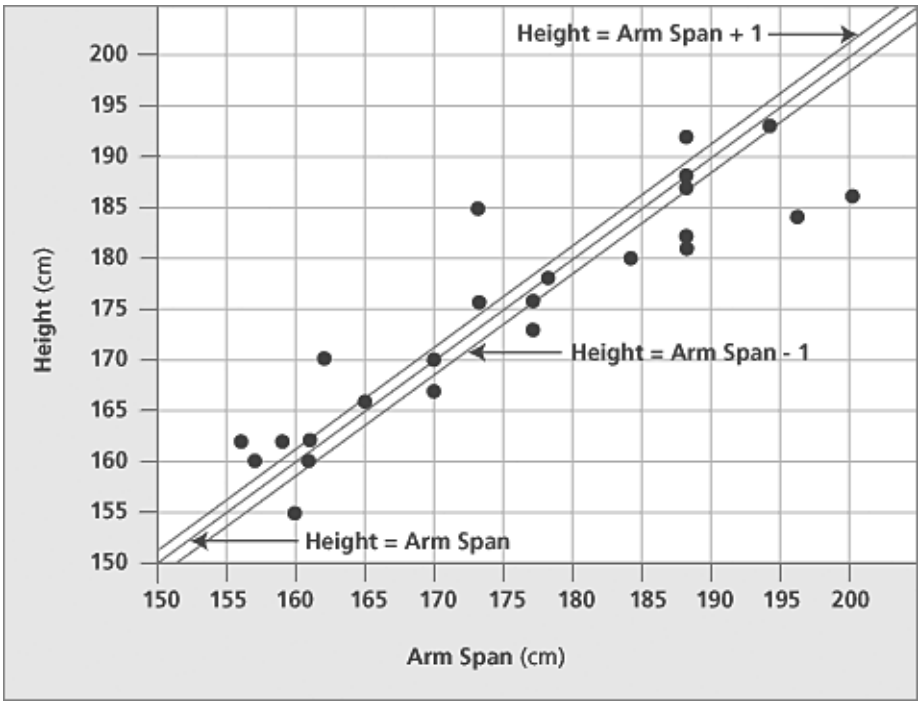

Problem D3. Let's consider two other lines for describing the relationship between Height and Arm Span:

- Height = Arm Span + 1
- Height = Arm Span - 1

The following scatter plot includes the graphs of all three lines:

Based on a visual inspection, which of these three lines does the best job of describing the trend in the data points? Explain why you chose this line.

Error

You should have decided in Problem D3 that two of the three lines are better candidates for describing the trend in the data points. The line Height = Arm Span has nine points that are above the line, three that are on the line, and 12 that are below the line. The line Height = Arm Span - 1 has 12 points that are above the line, four that are on the line, and eight that are below the line.

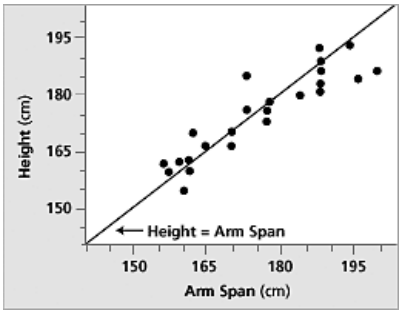

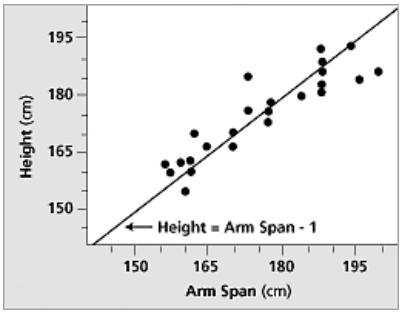

So which of these lines is "better" at describing the relationship? While personal judgement is useful, statisticians prefer to use more objective methods. To develop criteria for identifying the "better" line, we'll use a concept developed in Part C: the vertical distance from a point to a line.

Part D, cont'd.

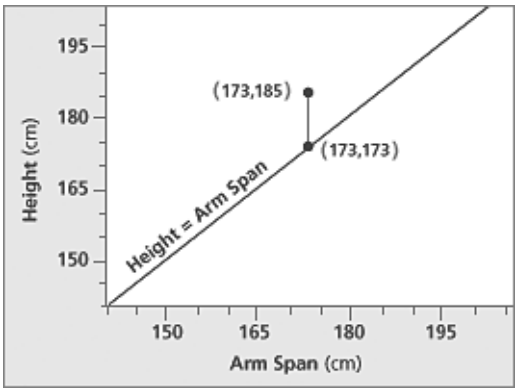

Person 11, whose arm span is 173 cm and whose height is 185 cm, is represented by the point (173,185) in the scatter plot. If you were to use the line to predict person 11's height based on his or her arm span, the predicted values would be represented by the point (173,173), which lies on the line Height = Arm Span. The scatter plot thus far looks like this:

The difference between the actual observed height (Y) and the corresponding hypothetical, predicted height (on the line) is called the error. If we use YL (Y on the line) to designate the Y coordinate that represents the predicted height, then we calculate the error as follows:

Error = Y - YL

In other words, Error = Actual Observed Height - Predicted Height (on the line).

Finally, the vertical distance between an actual height and a hypothetical, predicted height can be expressed as:

Distance = |Y - YL| = |Error|

Let's see how this works for the line Height = Arm Span (i.e., YL = X).

The following table shows the arm span (X), the actual observed height (Y), the predicted height based on the line Height = Arm Span (i.e., YL = X), the error, and the vertical distance between the person's observed height (Y) and predicted height (YL) for Persons 1 through 6 in our study:

Person #	Arm Span (X)	Height (Y)	YL = X	Error = Y - YL	Distance = |Y - YL|
1	156	162	156	6	6
2	157	160	157	3	3
3	159	162	159	3	3
4	160	155	160	-5	5
5	161	160	161	-1	1
6	161	162	161	1	1

Part D, cont'd.

Problem D4. Complete this table for the remaining 18 people.

Person #	Arm Span (X)	Height (Y)	YL = X	Error =Y - YL	Distance =|Y - YL|
7	162	170			
8	165	166			
9	170	170			
10	170	167			
11	173	185			
12	173	176			
13	177	173			
14	177	176			
15	178	178			
16	184	180			
17	188	188			
18	188	187			
19	188	182			
20	188	181			
21	188	192			
22	194	193			
23	196	184			
24	200	186			

Here are some observations about this table:

- A point above the line is indicated by a positive value of (Y - YL); this is called a positive error.
- A point below the line is indicated by a negative value of (Y - YL); this is called a negative error.
- A point is *on* the line when (Y - YL) equals 0, and there is no error.
- The vertical distance from a point to the line YL = X is the absolute value of the error. The smaller this distance is, the closer the actual data point is, vertically, to the line.

One measure of how well a particular line describes the trend in bivariate data is the total of the vertical distances. When comparing two lines, the line with the smaller total of the vertical distances is the "better" line in terms of how well it describes the linear relationship between the two variables. For the line Height = Arm Span (i.e., YL = X), this is the sum of the sixth column in the previous two tables combined, which is 100.

But perhaps people aren't really "square." Might a better prediction be that height is one centimeter shorter than arm span? Let's see how well the line Height = Arm Span - 1 (i.e., YL = X - 1) describes the trend.

Part D, cont'd.

The following table shows the arm span (X), the actual observed height (Y), the predicted height based on the line YL = X - 1, the error, and the vertical distance between the person's observed height (Y) and predicted height (YL) for Persons 1 through 6 in our study:

Person #	Arm Span (X)	Height (Y)	YL = X - 1	Error = Y - YL	Distance = |Y - YL|
1	156	162	155	7	7
2	157	160	156	4	4
3	159	162	158	4	4
4	160	155	159	-4	4
5	161	160	160	0	0
6	161	162	160	2	2

Problem D5. Complete the table for the remaining 18 people. Then compute the total vertical distance for the line Height = Arm Span - 1, and compare the result to the total vertical distance for the line Height = Arm Span. Based on your calculations, which line provides the better fit?

Person #	Arm Span (X)	Height (Y)	YL = X - 1	Error = Y - YL	Distance = |Y - YL|
7	162	170			
8	165	166			
9	170	170			
10	170	167			
11	173	185			
12	173	176			
13	177	173			
14	177	176			
15	178	178			
16	184	180			
17	188	188			
18	188	187			
19	188	182			
20	188	181			
21	188	192			
22	194	193			
23	196	184			
24	200	186			

Part D, cont'd.

The SSE

Another way to see how close an individual's data point is to a line is to square the error. This is similar to how you calculated the variance in Session 5, where you squared the distances from the mean. Like the absolute value, each squared error produces a positive number. Again, for each individual point, the smaller the squared error, the closer the actual data point is to the line. Here are the squared errors for Persons 1 through 12:

Person #	Arm Span (X)	Height (Y)	YL = X	Error = Y - YL	$(\text{Error})^2 = (Y - YL)^2$
1	156	162	156	6	36
2	157	160	157	3	9
3	159	162	159	3	9
4	160	155	160	-5	25
5	161	160	161	-1	1
6	161	162	161	1	1
7	162	170	162	8	64
8	165	166	165	1	1
9	170	170	170	0	0
10	170	167	170	-3	9
11	173	185	173	12	144
12	173	176	173	3	9

Problem D6. Complete the table to find the squared error for the remaining 12 people.

Person #	Arm Span (X)	Height (Y)	YL = X	Error = Y - YL	$(\text{Error})^2 = (Y - YL)^2$
13	177	173			
14	177	176			
15	178	178			
16	184	180			
17	188	188			
18	188	187			
19	188	182			
20	188	181			
21	188	192			
22	194	193			
23	196	184			
24	200	186			

Part D, cont'd.

Another measure of how well a particular line describes the relationship in bivariate data is the total of the squared errors. When comparing two lines, the line with the smaller total of the squared errors is the "better" line in terms of how well it describes the linear relationship between the two variables. For the line Height = Arm Span, this is the sum of the sixth column in the previous two tables, which is 784.

This quantity, the sum of squared errors (SSE), is what statisticians prefer to use when comparing different lines for potential fit. If you could consider all possible lines, then the one with the smallest SSE is called the least squares line; it may also be referred to as the line of best fit.

Before we determine the SSE for the line Height = Arm Span - 1 (i.e., YL = X - 1), let's take a look at Person 1 and the line YL = X - 1:

Person #	**Arm Span (X)**	**Height (Y)**	**YL = X**	**Error = Y - YL**	**(Error)^2 = (Y - YL)^2**
1	156	162	155	7	49

Person 1's squared error can be represented on the graph as a square with a side whose length is |Y - YL|:

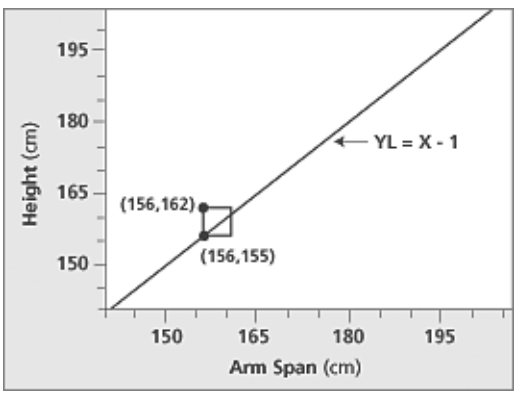

The following is the scatter plot for the data and a graph of the line YL = X - 1.

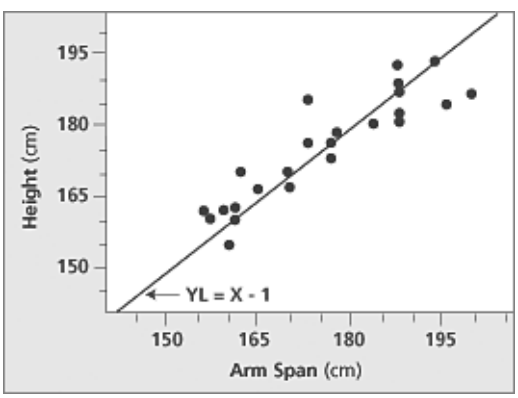

Note once again that a point above the line is indicated by a positive error, a point below the line is indicated by a negative error; and a point is on the line when the error is 0.

Part D, cont'd.

The following table shows the arm span (X), the observed height (Y), the predicted height based on the line Height = Arm Span - 1 (i.e., YL = X - 1), the error, and the vertical distance between the person's observed height (Y) and predicted height (YL) for Persons 1 through 6 in our study:

Person #	Arm Span (X)	Height (Y)	YL = X - 1	Error = Y - YL	$(\text{Error})^2 = (Y - YL)^2$
1	156	162	155	7	49
2	157	160	156	4	16
3	159	162	158	4	16
4	160	155	159	-4	16
5	161	160	160	0	0
6	161	162	160	2	4

Problem D7. Complete the table below for the remaining 18 people. Then compute the sum of the squared errors for the line Height = Arm Span - 1, and compare the result to the sum of squared errors for the line Height = Arm Span. Based on your calculations, which line provides a better fit?

Person #	Arm Span (X)	Height (Y)	YL = X - 1	Error = Y - YL	$(\text{Error})^2 = (Y - YL)^2$
7	162	170			
8	165	166			
9	170	170			
10	170	167			
11	173	185			
12	173	176			
13	177	173			
14	177	176			
15	178	178			
16	184	180			
17	188	188			
18	188	187			
19	188	182			
20	188	181			
21	188	192			
22	194	193			
23	196	184			
24	200	186			

Part D, cont'd.

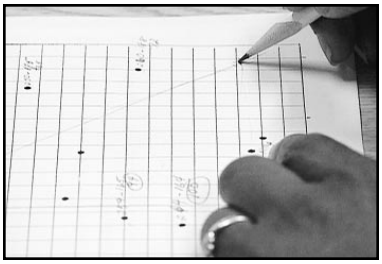

Video Segment (approximate time 16:44-18:01): You can find this segment on the session video approximately 16 minutes and 44 seconds after the Annenberg/CPB logo. Use the video image to locate where to begin viewing.

In this video segment, Professor Kader introduces two rules: the sum of errors and the sum of squared errors. He explains that these are used to evaluate how well any given line fits a data set and how well each line can predict the value of one variable when the value of the other variable is known.

More Lines

Can we do better? Recall that for the 24 people in this study, the mean arm span is 175.5 cm and the mean height is 174.8 cm. Note that the mean arm span is .7 cm longer than the mean height. This suggests that we might try the line Height = Arm Span - .7 to describe the trend in our bivariate data. Let's see how this line compares with the previous models.

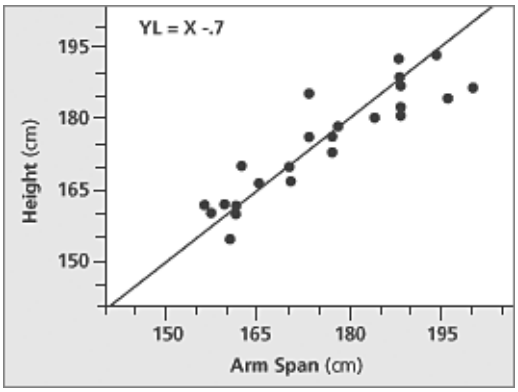

Here is the scatter plot of the data and a graph of the line YL = X - .7:

Part D, cont'd.

Here is the table for the line YL = X - .7:

Person #	Arm Span (X)	Height (Y)	YL = X - .7	Error = Y - YL	(Error)² = (Y - YL)²
1	156	162	155.3	6.7	44.89
2	157	160	156.3	3.7	13.69
3	159	162	158.3	3.7	13.69
4	160	155	159.3	-4.3	18.49
5	161	160	160.3	-0.3	0.09
6	161	162	160.3	1.7	2.89
7	162	170	161.3	8.7	75.69
8	165	166	164.3	1.7	2.89
9	170	170	169.3	0.7	0.49
10	170	167	169.3	-2.3	5.29
11	173	185	172.3	12.7	161.29
12	173	176	172.3	3.7	13.69
13	177	173	176.3	-3.3	10.89
14	177	176	176.3	-0.3	0.09
15	178	178	177.3	0.7	0.49
16	184	180	183.3	-3.3	10.89
17	188	188	187.3	0.7	0.49
18	188	187	187.3	-0.3	0.09
19	188	182	187.3	-5.3	28.09
20	188	181	187.3	-6.3	39.69
21	188	192	187.3	4.7	22.09
22	194	193	193.3	-0.3	0.09
23	196	184	195.3	-11.3	127.69
24	200	186	199.3	-13.30	176.89

For this line, the sum of squared errors is 770.56, which makes it a slightly better model than the line YL = X - 1 (whose SSE was 772).

Part D, cont'd.

Problem D8. Here are the three lines we've considered, plus two new ones:

YL = X	SSE = 784
YL = X + 1	SSE = 844
YL = X - 1	SSE = 772
YL = X - 2	SSE = 808
YL = X - .7	SSE = 770.56

a. Judging on the basis of the SSE, which is the best line? Which is the worst?

b. What other ways could we change the line equation in an attempt to further reduce the SSE?

c. Is it possible to reduce the SSE to 0? Why or why not?

We have examined several lines that have yielded different SSEs. The lines, however, had one thing in common: They all had a slope of 1, so they were all parallel. Keep in mind that the slope of a line is often described as the ratio of rise to run. The formula for slope is: slope = (change in Y) / (change in X). Now, let's investigate a line with a different slope to describe the trend in the data.

One such line, with slope 0.75, passes through (164, 164) and (188, 182) and near many of the other data points; its equation is YL = 0.75X + 41. Let's compare this line to line YL = X - .7, which is the best fit we have found so far.

Note that these two lines are not parallel since they have different slopes.

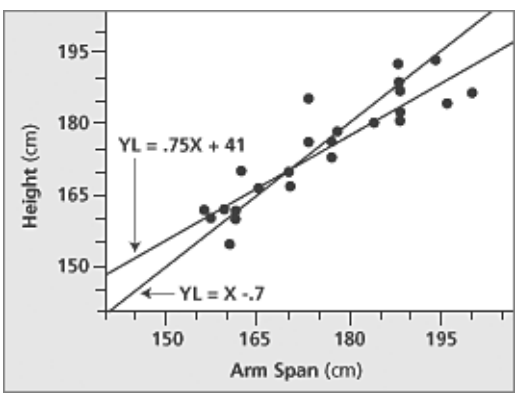

Here is the scatter plot of the 24 people and the graph of the lines YL = .75X + 41 and YL = X - .7:

Part D, cont'd.

Here is the table to find the SSE for the line YL = .75X + 41:

Person #	Arm Span (X)	Height (Y)	YL = .75X + 41	Error = Y - YL	$(\text{Error})^2 = (Y - YL)^2$
1	156	162	158	4	16
2	157	160	158.75	1.25	1.5625
3	159	162	160.25	1.75	3.0625
4	160	155	161	-6	36
5	161	160	161.75	-1.75	3.0625
6	161	162	161.75	0.25	0.0625
7	162	170	162.5	7.5	56.25
8	165	166	164.75	1.25	1.5625
9	170	170	168.5	1.5	2.25
10	170	167	168.5	-1.5	2.25
11	173	185	170.75	14.25	203.0625
12	173	176	170.75	5.25	27.5625
13	177	173	173.75	-0.75	0.5625
14	177	176	173.75	2.25	5.0625
15	178	178	174.5	3.5	12.25
16	184	180	179	1	1
17	188	188	182	6	36
18	188	187	182	5	25
19	188	182	182	0	0
20	188	181	182	-1	1
21	188	192	182	10	100
22	194	193	186.5	6.5	42.25
23	196	184	188	-4	16
24	200	186	191	-5	25

The SSE for the line YL = .75X + 41 is 616.8 (as compared to 770.56). So this new line, with its different slope, turns out to be a better fit for the data set. **[See Note 3]**

Note 3. Fathom Dynamic Statistics Software, used by the participants, is helpful in creating graphical representations of data. If you try the problems in Part D using Fathom Software, you will be able to test various slopes and intercepts. For more information on Fathom, go to the Key Curriculum Press Web site at www.keypress.com/fathom/.

Part D, cont'd.

Summary

In this session, we saw how the SSE can be used as criteria to determine which line best fits a set of data points. The best fit is the line with the smallest SSE. This line is referred to as the least squares line because, for a given set of data points, it is the line that minimizes the sum of the squared errors. In the Interactive Activity on the course Web site (see box at right), you can see how these squares can be represented graphically. The least squares line is the line that minimizes the total area of all the squares formed when the vertical distance from the data points to the line is used as the side lengths of the squares. **[See Note 4]**

Try It Online! **www.learner.org**

You can explore how these squares can be represented graphically online as an Interactive Activity. Go to the *Data Analysis, Statistics, and Probability* Web site at www.learner.org/learningmath and find Session 7, Part D.

Homework

Person #	Forearm Length	Foot Length
1	287	271
2	243	261
3	237	230
4	227	225
5	247	236
6	264	252
7	247	243
8	247	247
9	251	238
10	254	274
11	277	256
12	303	305
13	285	273
14	254	234
15	280	290
16	264	265
17	261	241
18	292	292
19	248	228
20	253	252

Is there an association between the length of your forearm (elbow to wrist) and the length of your feet?

In the chart at left are measurements, in millimeters, for forearm length and right-foot length for 20 people:

N = 20 measurements

Mean forearm length = 262.1

Mean foot length = 255.7

Note 4. More advanced presentations of this topic use such ideas as the standard deviation around the regression line and the coefficient R-Squared. The data in this session has been structured so that using the sum of squares for comparison gives a reasonable result.

Homework, cont'd.

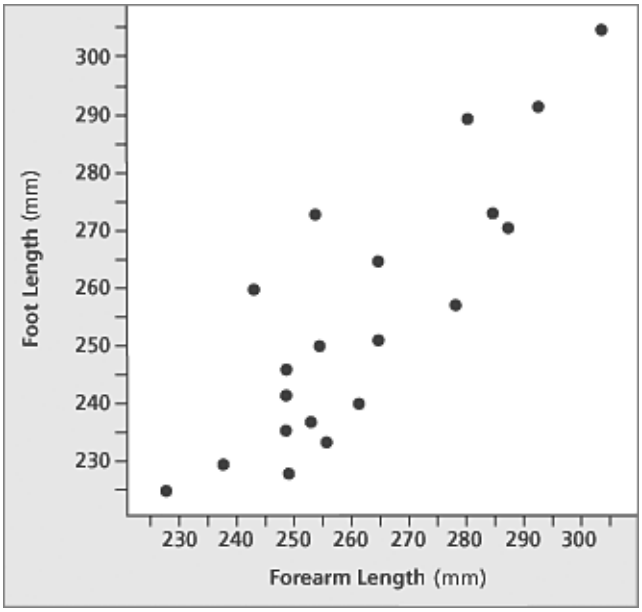

The scatter plot is below:

Problem H1. Describe the association between forearm length and foot length.

Problem H2. Use the mean forearm length and the mean foot length to determine the quadrants and number of points in each quadrant.

Problem H3.

a. Use the quadrants from Problem H2 to create the contingency table for this data.

b. What percentage of people with above-average forearm lengths also have above-average foot lengths?

c. What percentage of people with above-average forearm lengths also have below-average foot lengths?

d. What percentage of people with below-average forearm lengths also have below-average foot lengths?

e. What percentage of people with below-average forearm lengths also have above-average foot lengths?

f. What do these percentages say about the strength of the association between forearm length and foot length?

Homework, cont'd.

Problem H4. Consider the line Foot Length = Forearm Length (i.e., YL = X).

a. Complete the table below.

b. Determine the SSE for this data.

Person #	Forearm Length (X)	Foot Length (Y)	YL = X	Error = Y - YL	$(\text{Error})^2 = (Y - YL)^2$
1	287	271			
2	243	261			
3	237	230			
4	227	225			
5	247	236			
6	264	252			
7	247	243			
8	247	247			
9	251	238			
10	254	274			
11	277	256			
12	303	305			
13	285	273			
14	254	234			
15	280	290			
16	264	265			
17	261	241			
18	292	292			
19	248	228			
20	253	252			

Homework, cont'd.

Problem H5. Consider the line Foot Length = Forearm Length + 4 (i.e., YL = X + 4).

a. Complete the table below.

b. Determine the SSE for this data.

Person #	Forearm Length (X)	Foot Length (Y)	YL = X + 4	Error = Y - YL	$(\text{Error})^2 = (Y - YL)^2$
1	287	271			
2	243	261			
3	237	230			
4	227	225			
5	247	236			
6	264	252			
7	247	243			
8	247	247			
9	251	238			
10	254	274			
11	277	256			
12	303	305			
13	285	273			
14	254	234			
15	280	290			
16	264	265			
17	261	241			
18	292	292			
19	248	228			
20	253	252			

Problem H6. Compare the SSE in Problem H4 with the SSE in Problem H5. Which line provides a "better" fit? Explain.

Tips

Part B: Contingency Tables

Tip B3. The proportions in the "Above Average" row will be out of 13. Once you find the proportions, use them to find the percentages.

Part C: Modeling Linear Relationships

Tip C10. Answer questions (c) and (d) by comparing those points to the line Height = Arm Span.

Solutions

Part A: Scatter Plots

Problem A1. No, the data are not sorted by height; for example, the first three heights are 162 cm, 160 cm, and 162 cm. However, the data generally appear to be listed in increasing order. The wider we find a person's arm span to be, the greater we might expect that person's height to be, although clearly there is some variation to this rule. The fact that height generally appears in increasing order suggests a positive association between height and arm span.

Problem A2.

a. Answers will vary.

b. Answers will vary, but generally the recorded information should sustain the observation that there is a positive association between height and arm span.

c. Answers will vary.

Problem A3. Yes, there appears to be a positive association. In general, the points in the graph move up and to the right. There are exceptions to this, but typically, an increase in arm span leads to an increase in height.

Problem A4.

a. Answers will vary.

b. Twelve of the 24 people have above-average arm spans.

c. Thirteen of the 24 people have above-average heights.

d. Eleven people have above-average arm spans and heights. One person has an above-average arm span but a below-average height. Two people have below-average arm spans but above-average heights. Ten people have below-average arm spans and heights.

Problem A5. Answers will vary.

Solutions, cont'd.

Problem A6.

a. No, this will not always happen, because we are considering the mean and not the median. The mean is not necessarily the median of the data; for example, when considering the heights for this group, we see that 13 people are above the mean and 11 are below it.

b. Anyone whose point is to the right of this line has an above-average arm span. In contrast, anyone whose point is to the left of the line has a below-average arm span.

Problem A7. Anyone whose point appears above this line has an above-average height. There are 13 such points.

Problem A8. Answers will vary.

Problem A9.

a. People in Quadrant I have above-average arm spans and heights.

b. People in Quadrant II have below-average arm spans and above-average heights.

c. People in Quadrant III have below-average arm spans and heights.

d. People in Quadrant IV have above-average arm spans and below-average heights.

Problem A10.

a. Yes, most people who have above-average arm spans also have above-average heights. By counting the points, we can see that 11 of the 12 people with above-average arm spans also have above-average heights.

b. Yes, most people who have below-average arm spans also have below-average heights. By counting the points, we can see that 10 of the 12 people with below-average arm spans also have below-average heights.

Part B: Contingency Tables

Problem B1.

a. Yes. Of the 12 people with below-average arm spans, 10 have below-average heights.

b. Yes. Of the 12 people with above-average arm spans, 11 have above-average heights.

c. These answers suggest a positive association between arm span and height.

Problem B2.

a. Yes. Of the 11 people with below-average heights, 10 have below-average arm spans.

b. Yes. Of the 13 people with above-average heights, 11 have above-average arm spans.

Solutions, cont'd.

Problem B3. Here are the completed tables:

Row proportions:

Height (cm)	Below Average	Above Average	Row Total
Above Average	2/13	11/13	13/13
Below Average	10/11	1/11	11/11

Arm Span (cm)

Row percentages:

Height (cm)	Below Average	Above Average	Row Total
Above Average	15.4%	84.6%	100%
Below Average	90.9%	9.1%	100%

Arm Span (cm)

Since 90.9% of the people with below-average heights also have below-average arm spans, and 84.6% of the people with above-average heights also have above-average arm spans, this again indicates a strong positive association between height and arm span.

Part C: Modeling Linear Relationships

Problem C1. Even though we have established an association, we have not established a description of the nature of the relationship between height and arm span. This question seeks to investigate a *specific* relationship between arm span and height. Put another way, there are many positive associations (e.g., the association between years of job experience and salary), but the relationship between the variables is *not* that they are the same (i.e., "square").

Problem C2. Answers will vary, but you should generally find the heights and arm spans to be approximately the same.

Solutions, cont'd.

Problem C3.

a. It tells you that this person's height is greater than his or her arm span, and that this person is not "square." It does not tell you the person's exact height or arm span.

b. It tells you that this person's height is less than his or her arm span, and that this person is not "square." Again, it does not tell you this person's exact height or arm span.

c. It tells you that this person's height and arm span are equal, and that this person is "square."

Problem C4.

a. Two of the five people, Persons 1 and 6, have heights that are greater than their arm spans.

b. Two of the five people, Persons 14 and 19, have heights that are less than their arm spans.

c. Person 19 has the largest difference, 6 cm.

d. Person 9 has the smallest difference, 0 cm. Person 9 is "square."

Problem C5.

a. Nine people have heights that are greater than their arm spans.

b. Twelve people have heights that are less than their arm spans.

c. Three people have heights that are equal to their arm spans.

d. Persons 5, 6, 8, 14, 18, and 22—the six people with the smallest non-zero difference (±1) in their heights and arm spans—come the closest to being a square without *actually* being a square.

e. Persons 24, 23, 11, 7, and 20—the people with the greatest difference (positive or negative) between their heights and arm spans—are the most "non-square."

Problem C6.

a. Five people have heights and arm spans that differ by more than 6 cm.

b. Nine people have heights and arm spans that differ by less than 3 cm.

Problem C7.

a. Person 1's height is greater than his or her arm span, so the coordinates of that point will be above the line Height = Arm Span.

b. Person 9's height is equal to his or her arm span, so the coordinates of that point will be on the line Height = Arm Span.

c. Person 19's height is less than his or her arm span, so the coordinates of that point will be below the line Height = Arm Span.

d. Any point on the line Height = Arm Span represents a person who is "square." Any points that are not on this line would indicate that a person's height is either greater or less than that person's arm span.

Problem C8. Since the difference between height and arm span is greater for Person 1 than it is for Person 6, the point for Person 1 should be farther from the line Height = Arm Span than the point for Person 6.

Problem C9. The vertical distance for Person 14 is 1 ($|176 - 177| = |-1| = 1$). The vertical distance for Person 19 is 6 ($|182 - 188| = |-6| = 6$). In each case the calculation is performed as |Height – Arm Span|.

Problem C10.

a. The points for Persons 2 and 7 are above the line; therefore, their heights are greater than their arm spans.

b. The points for Persons 4 and 23 are below the line; therefore, their heights are less than their arm spans.

c. The point for Person 23 is the farthest from the line, vertically; therefore, Person 23 has the greatest difference between height and arm span.

d. The point for Person 2 is closest to the line, vertically; therefore, Person 2 has the smallest difference between height and arm span.

Problem C11.

a. Nine points are above the line, so nine people have heights that are greater than their arm spans.

b. Twelve points are below the line, so 12 people have heights that are less than their arm spans.

c. Three points are on the line, so three people have heights that are equal to their arm spans.

d. The points that are farthest from the line represent people who have the greatest differences between heights and arm spans. (These are the points for Persons 11, 23, and 24.)

e. The six points that are closest to the line represent the smallest differences between heights and arm spans. (These are the points for Persons 5, 6, 8, 14, 18, and 22.)

Part D: Fitting Lines to Data

Problem D1. Overall, there is an upward trend; that is, the points generally go up and to the right. This corresponds to the positive association between height and arm span.

Problem D2.

a. The line does a reasonably good job. Some points are above the line, some are below it, and some are on the line, but all are generally pretty close.

b. It looks like it may be possible for another line to be, overall, "closer" to these points.

Problem D3. Answers will vary. The lines Height = Arm Span and Height = Arm Span - 1 each seem to do a good job of dividing the points fairly evenly above and below the line, and matching the overall trend of data. It is difficult to distinguish between them without a more mathematical test. Each is clearly better than Height = Arm Span + 1, which lies above a majority of the points.

Solutions, cont'd.

Problem D4. Here is the completed table:

Person #	Arm Span (X)	Height (Y)	YL = X	Error = Y - YL	Distance = |Y - YL|
7	162	170	162	8	8
8	165	166	165	1	1
9	170	170	170	0	0
10	170	167	170	-3	3
11	173	185	173	12	12
12	173	176	173	3	3
13	177	173	177	-4	4
14	177	176	177	-1	1
15	178	178	178	0	0
16	184	180	184	-4	4
17	188	188	188	0	0
18	188	187	188	-1	1
19	188	182	188	-6	6
20	188	181	188	-7	7
21	188	192	188	4	4
22	194	193	194	-1	1
23	196	184	196	-12	12
24	200	186	200	-14	14

Problem D5. Here is the completed table:

Person #	Arm Span (X)	Height (Y)	YL = X - 1	Error = Y - YL	Distance = |Y - YL|
7	162	170	161	9	9
8	165	166	164	2	2
9	170	170	169	1	1
10	170	167	169	-2	2
11	173	185	172	13	13
12	173	176	172	4	4
13	177	173	176	-3	3
14	177	176	176	0	0
15	178	178	177	1	1
16	184	180	183	-3	3
17	188	188	187	1	1
18	188	187	187	0	0
19	188	182	187	-5	5
20	188	181	187	-6	6
21	188	192	187	5	5
22	194	193	193	0	0
23	196	184	195	-11	11
24	200	186	199	-13	13

For the model YL = X - 1, the total vertical distance is 7 + 4 + … + 13 = 100. Surprisingly, according to this measure of fit, the two lines are equally good. This suggests that another measure of best fit may be useful.

Solutions, cont'd.

Problem D6. Here is the completed table:

Person #	Arm Span (X)	Height (Y)	YL = X	Error = Y - YL	(Error)² = (Y - YL)²
13	177	173	177	-4	16
14	177	176	177	-1	1
15	178	178	178	0	0
16	184	180	184	-4	16
17	188	188	188	0	0
18	188	187	188	-1	1
19	188	182	188	-6	36
20	188	181	188	-7	49
21	188	192	188	4	16
22	194	193	194	-1	1
23	196	184	196	-12	144
24	200	186	200	-14	196

Problem D7. Here is the completed table:

Person #	Arm Span (X)	Height (Y)	YL = X - 1	Error = Y - YL	(Error)² = (Y - YL)²
7	162	170	161	9	81
8	165	166	164	2	4
9	170	170	169	1	1
10	170	167	169	-2	4
11	173	185	172	13	169
12	173	176	172	4	16
13	177	173	176	-3	9
14	177	176	176	0	0
15	178	178	177	1	1
16	184	180	183	-3	9
17	188	188	187	1	1
18	188	187	187	0	0
19	188	182	187	-5	25
20	188	181	187	-6	36
21	188	192	187	5	25
22	194	193	193	0	0
23	196	184	195	-11	121
24	200	186	199	-13	169

The sum of squared errors (SSE) is 49 + 16 + … + 169 = 772. Since this is less than the sum of squared errors for the line Height = Arm Span (which was 784), the line Height = Arm Span - 1 is a slightly better fit.

Solutions, cont'd.

Problem D8.

a. The best model is YL = X - .7 because it has the smallest SSE. The worst model is YL = X + 1 because it has the largest SSE.

b. As all of these lines have the same slope, if we changed the slope, we might find ways to reduce the SSE.

c. No, we cannot reduce the SSE to 0 unless all the data points lie on a straight line, which these 24 points clearly do not do.

Homework

Problem H1. Overall, there is a positive association between forearm length and foot length. On the graph, the points generally go up and to the right.

Problem H2. To find the quadrants, we must use the mean forearm and foot lengths, which we know are 262.1 mm and 255.7 mm, respectively.

Recall that:

- Quadrant I has points that correspond to people with above-average forearm and foot lengths.
- Quadrant II has points that correspond to people with below-average forearm lengths and above-average foot lengths.
- Quadrant III has points that correspond to people with below-average forearm and foot lengths.
- Quadrant IV has points that correspond to people with above-average forearm lengths and below-average foot lengths.

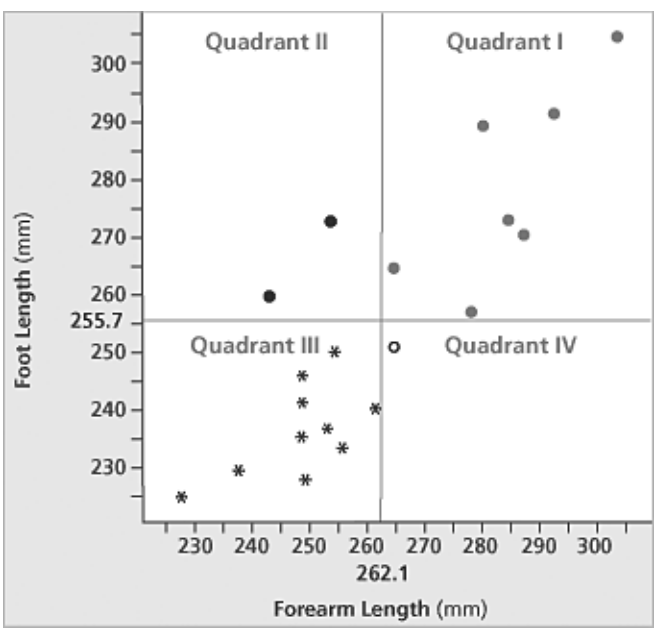

Here is the scatter plot divided into quadrants:

Solutions, cont'd.

Problem H2, cont'd.

This table shows which quadrant each point is in:

Forearm Length	Foot Length	Quadrant
287	271	I
243	261	II
237	230	III
227	225	III
247	236	III
264	252	IV
247	243	III
247	247	III
251	238	III
254	274	II
277	256	I
303	305	I
285	273	I
254	234	III
280	290	I
264	265	I
261	241	III
292	292	I
248	228	III
253	252	III

Problem H3.

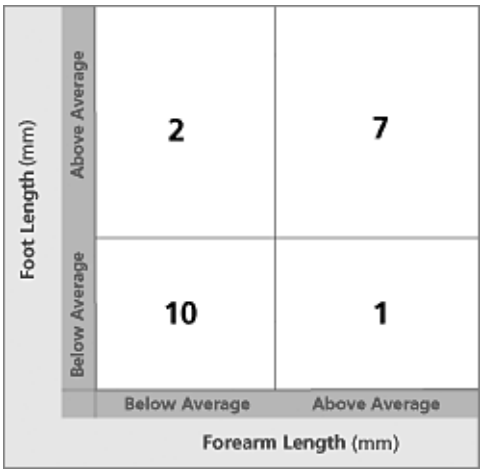

a. The contingency table is at left.

b. Of the eight people with above-average forearm lengths, 87.5% (7/8) also have above-average foot lengths.

c. Of the eight people with above-average forearm lengths, only 12.5% (1/8) have below-average foot lengths.

d. Of the 12 people with below-average forearm lengths, 83.3% (10/12) also have below-average foot lengths.

e. Of the 11 people with below-average forearm lengths, only 16.7% (2/12) have above-average foot lengths.

f. These percentages say that there is a fairly strong (more than 80%) positive association between forearm length and foot length.

Solutions, cont'd.

Problem H4.

a. Here is the completed table:

Person #	Forearm Length (X)	Foot Length (Y)	YL = X	Error = Y - YL	$(\text{Error})^2 = (Y - YL)^2$
1	287	271	287	-16	256
2	243	261	243	18	324
3	237	230	237	-7	49
4	227	225	227	-2	4
5	247	236	247	-11	121
6	264	252	264	-12	144
7	247	243	247	-4	16
8	247	247	247	0	0
9	251	238	251	-13	169
10	254	274	254	20	400
11	277	256	277	-21	441
12	303	305	303	2	4
13	285	273	285	-12	144
14	254	234	254	-20	400
15	280	290	280	10	100
16	264	265	264	1	1
17	261	241	261	-20	400
18	292	292	292	0	0
19	248	228	248	-20	400
20	253	252	253	-1	1

b. The SSE, (256 + 324 + … + 400 + 1), is 3,374.

Solutions, cont'd.

Problem H5.

a. Here is the completed table:

Person #	Forearm Length (X)	Foot Length (Y)	YL = X + 4	Error = Y - YL	$(\text{Error})^2 = (Y - YL)^2$
1	287	271	291	-20	400
2	243	261	247	14	196
3	237	230	241	-11	121
4	227	225	231	-6	36
5	247	236	251	-15	225
6	264	252	268	-16	256
7	247	243	251	-8	64
8	247	247	251	-4	16
9	251	238	255	-17	289
10	254	274	258	16	256
11	277	256	281	-25	625
12	303	305	307	-2	4
13	285	273	289	-16	256
14	254	234	258	-24	576
15	280	290	284	6	36
16	264	265	268	-3	9
17	261	241	265	-24	576
18	292	292	296	-4	16
19	248	228	252	-24	576
20	253	252	257	-5	25

b. The SSE, (400 + 196 + … + 576 + 25), is 4,558.

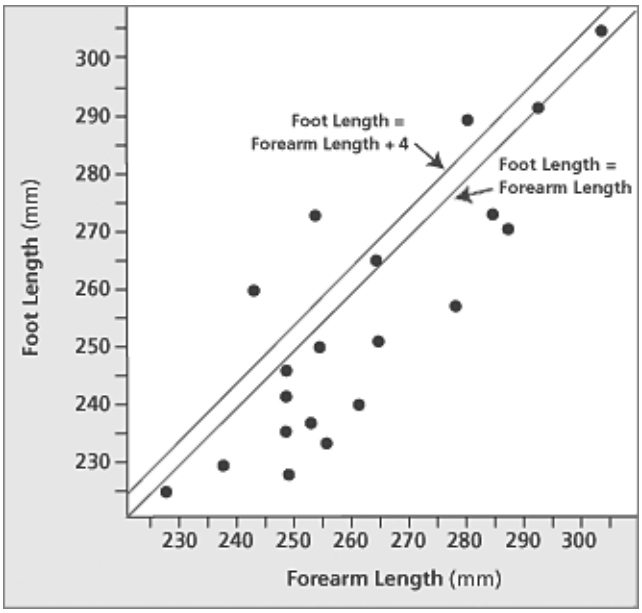

Problem H6. The first SSE is smaller, which means that the line Foot Length = Forearm Length is a better fit to the data than the line Foot Length = Forearm Length + 4. On the right is an illustration of these two lines on top of the data set:

As you can see from the graph, the line Foot Length = Forearm Length is a closer representation of the data than the line Foot Length = Forearm Length + 4.

Notes